PRACTA

Created At:
2025-06-28 11:02
By: PRACTA Academy

PRACTA Beta Exam

General Knowledge and Reasoning

ID: EXAM-BETA-001

Question 1: A function f(x) = $2x^2$ - 8x + k has its minimum at x = 2. Which value of k makes f(x) = 0 have two distinct real roots?

A k ¡ 0

B k ¿ 0

C k = 0

D k ¡ 8

E k ¿ 8

Question 2: In a group, there are four friends: Ana, Bruno, Clara, and Daniel. It is known that: - If Ana goes to the movies, then Bruno goes too. - If Bruno doesn't go, then Clara goes. - Daniel goes only if Clara goes. If Ana does not go to the movies, who certainly goes?

A Bruno

B Clara

C Daniel

D Ana

E Nobody

Question 3: An object is launched vertically upwards with an initial speed of 20 m/s. The local gravity is 10 m/s^2. What is the maximum height reached?

A 10 m

B 20 m

C 30 m

D 40 m

E 50 m

Question 4: Read the excerpt: "Technology never sleeps, but should we?" Which option best expresses the main theme?

A The need to switch off electronic devices.

B The impact of technology on human sleep.

C The constant evolution of science.

D The link between electricity and productivity.

E The rise of artificial intelligence.

Question 5: Choose the option that best completes the sentence: "If I ____ more time, I would travel around the world."

A has
B have
C had
D will have
E having

Question 6: What is the sum of all integers from 1 to 100 inclusive?

A 5050
B 5000
C 4950
D 5150
E 5500

Question 7: A car accelerates from 10 m/s to 30 m/s in 4 seconds. What is the average acceleration?

A 4 m/s^2
B 5 m/s^2
C 6 m/s^2
D 7 m/s^2
E 8 m/s^2

Question 8: All PRACTA students love challenges. Matheus is a PRACTA student. Therefore:

A Matheus doesn't like challenges.

B Matheus might like challenges.

C Matheus likes challenges.

D Matheus hates challenges.

E Nothing can be concluded.

Question 9: Which of these elements is liquid at room temperature?

A Iron

B Mercury

C Aluminum

D Zinc

E Copper

Question 10: What is the main goal of the annual COP conferences organized by the UN?

A Discuss global economy

B Debate human rights

C Promote peace agreements

D Negotiate actions against climate change

E Regulate international trade

PRACTA

Answer Sheet

1. A B C D E
2. A B C D E
3. A B C D E
4. A B C D E
5. A B C D E
6. A B C D E
7. A B C D E
8. A B C D E
9. A B C D E
10. A B C D E